SORTUZZ

GEOMETRIA

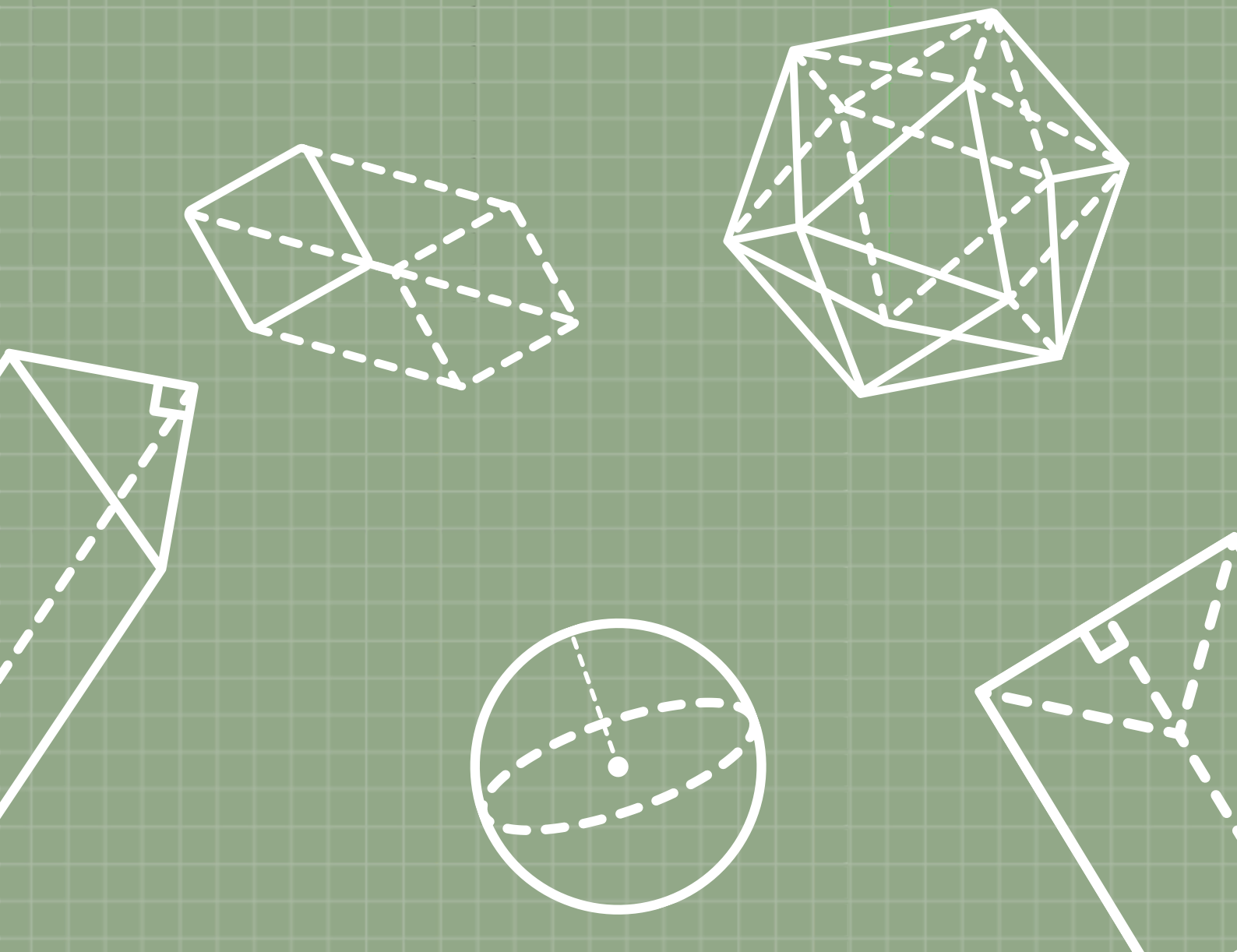

SORTUZZ

Osatu forma bakoitzaren ezaugarriekin:

Alde kopurua = _____

Angelu kopurua = _____

Erpin kopurua = _____

Alde kopurua = _____

Angelu kopurua = _____

Erpin kopurua = _____

Alde kopurua = _____

Angelu kopurua = _____

Erpin kopurua = _____

Alde kopurua = _____

Angelu kopurua = _____

Erpin kopurua = _____

Alde kopurua = _____

Angelu kopurua = _____

Erpin kopurua = _____

Alde kopurua = _____

Angelu kopurua = _____

Erpin kopurua = _____

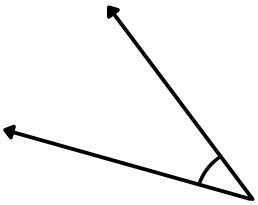

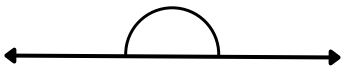

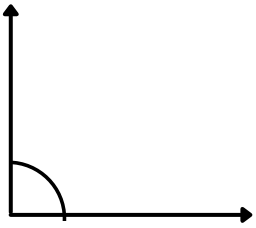

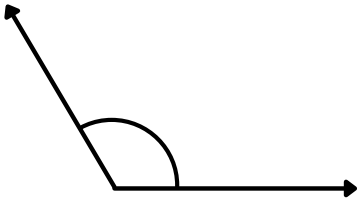

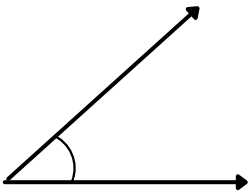

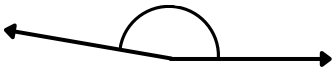

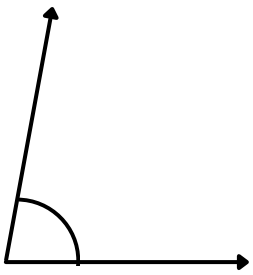

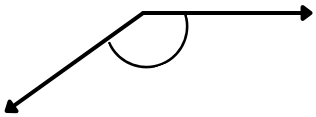

SORTUZZ

Erreparatu **aldeei** eta sailkatu.

Erreparatu **angeluei** eta sailkatu.

SORTUZZ

Zenbat gradu neurtzen dute hurrengo angeluak?

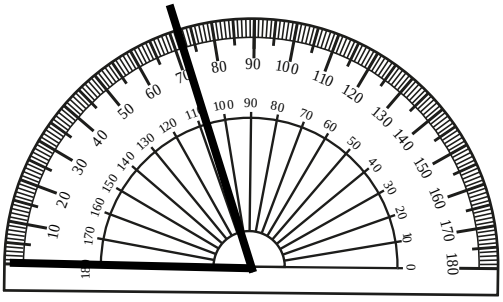

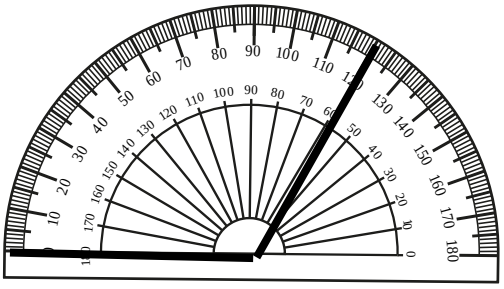

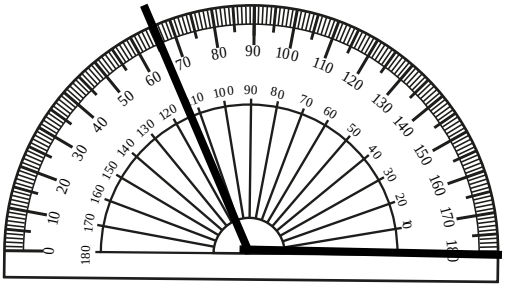

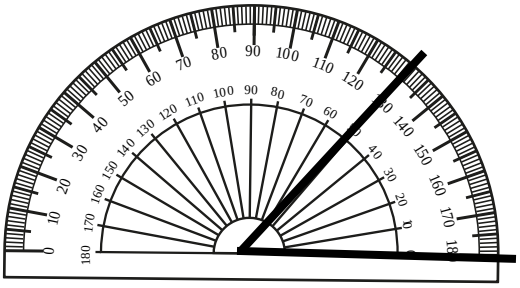

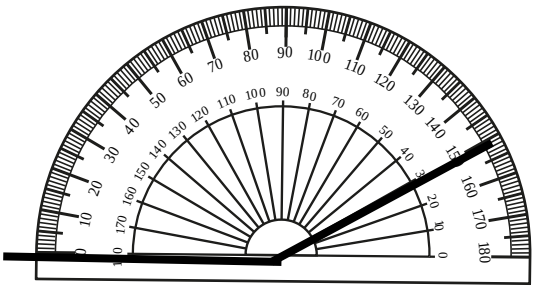

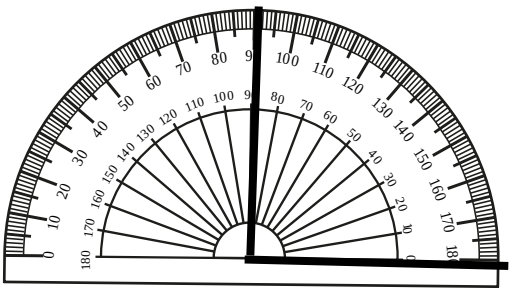

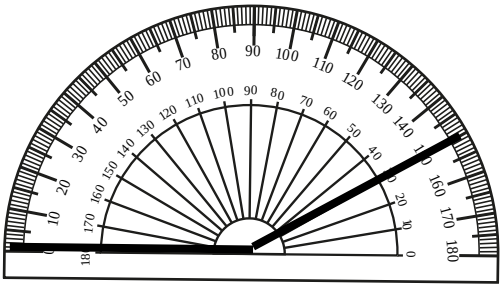

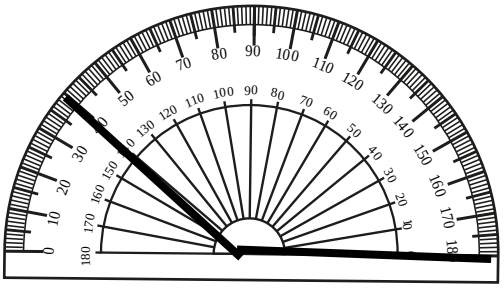

SORTUZZ

Sortu angeluak e mándalo gradual kontuan izanda.

80°

110°

35°

90°

135°

55°

150°

45°

SORTUZZ

	ZENBAT ALDE DITU?	IRREGULARRA ALA ERREGULARRA DA?	ZELAN DU IZENA?
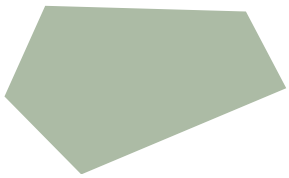			
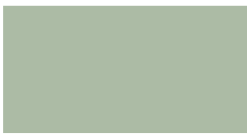			
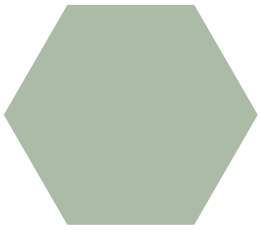			
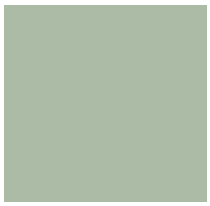			
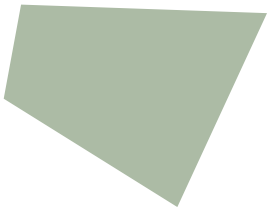			
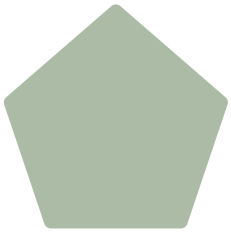			

SORTUZZ

	ZENBAT ALDE DITU?	IRREGULARRA ALA ERREGULARRA DA?	ZELAN DU IZENA?
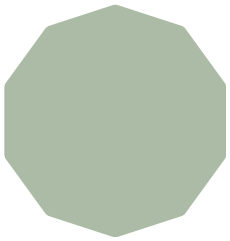			
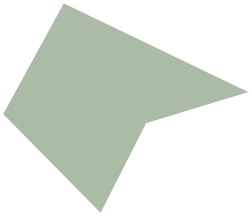			
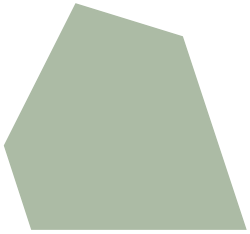			
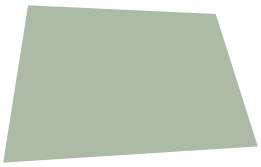			
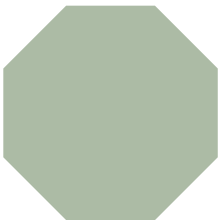			
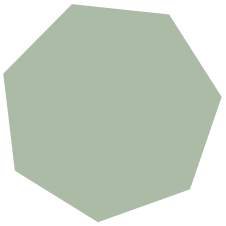			

SORTUZZ

Kalkulatu irudi bakoitzaren perimetroa:

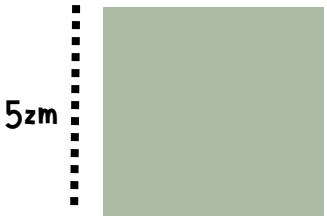

P=

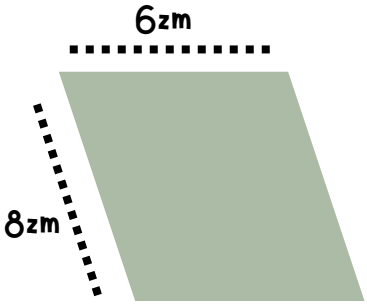

P=

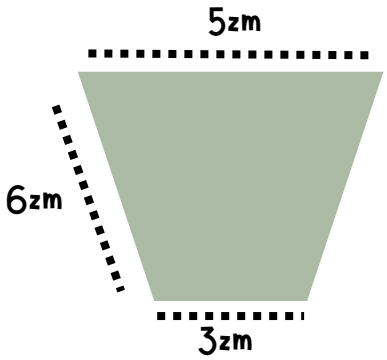

P=

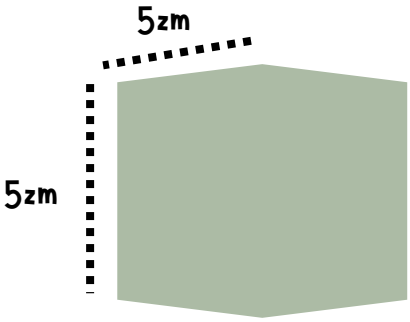

P=

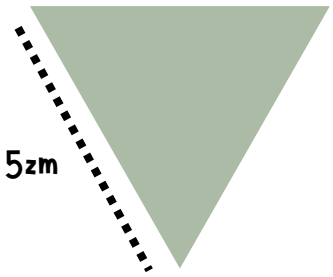

P=

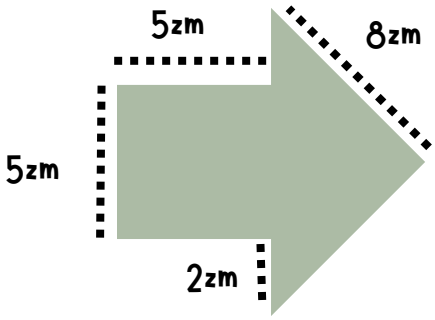

P=

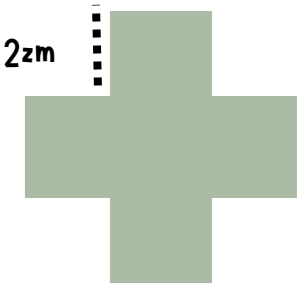

P=

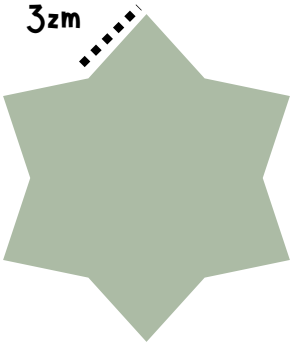

P=

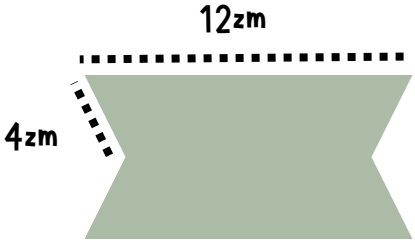

P=

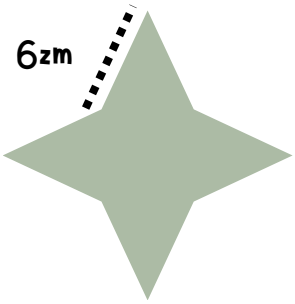

P=

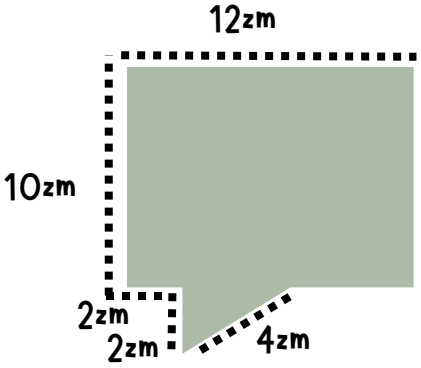

P=

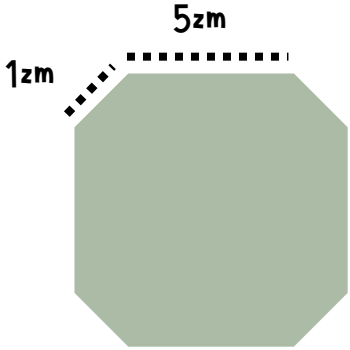

P=

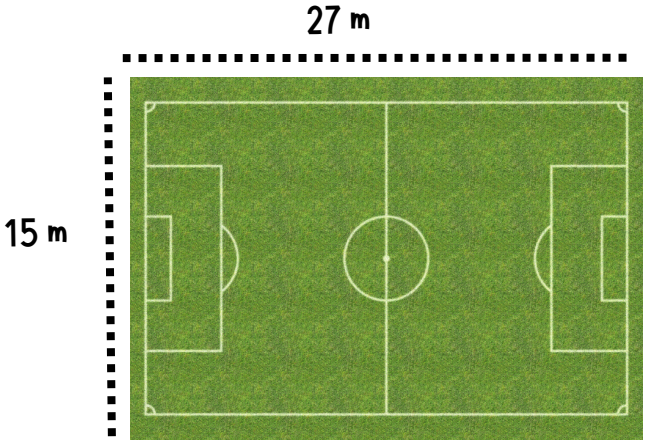

Kalkulatu irudi bakoitzaren perimetroa eta azalera:

FORMA:

FORMULAK:

- **P=**
- **A=**

P= **A=**

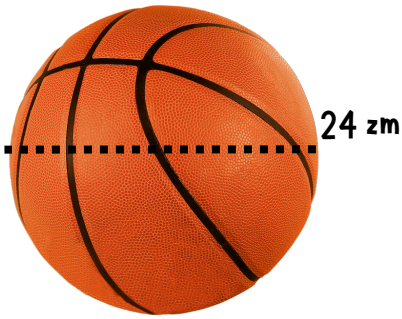

FORMA:

FORMULAK:

- **P=**
- **A=**

P= **A=**

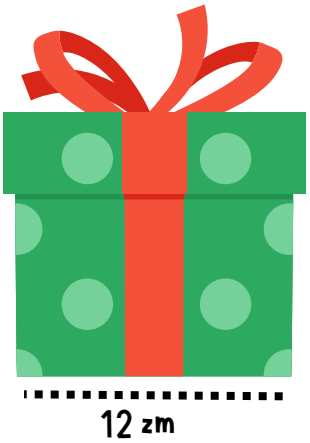

FORMA:

FORMULAK:

- **P=**
- **A=**

P= **A=**

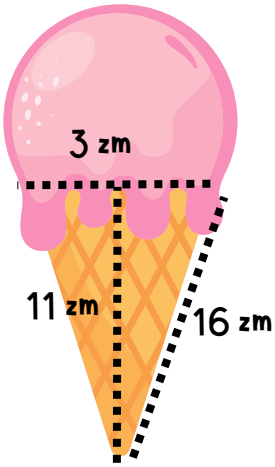

FORMA:

FORMULAK:

- **P=**
- **A=**

P= **A=**

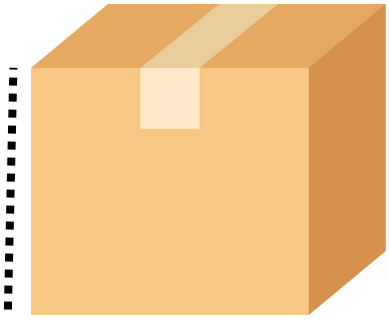

Kalkulatu irudi bakoitzaren perimetroa eta azalera:

FORMA:

FORMULAK:

- **P=**
- **A=**

P= **A=**

FORMA:

FORMULAK:

- **P=**
- **A=**

P= **A=**

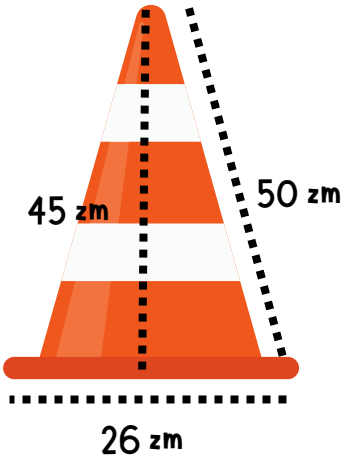

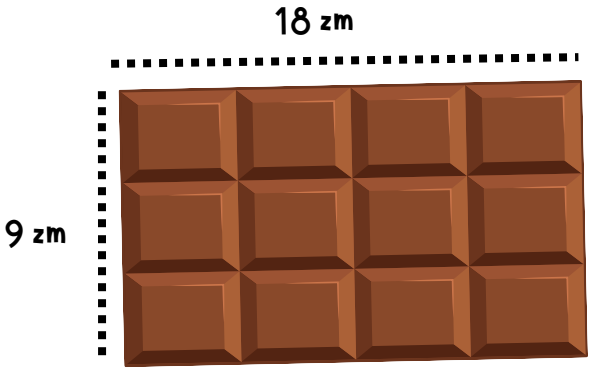

FORMA:

FORMULAK:

- **P=**
- **A=**

P= **A=**

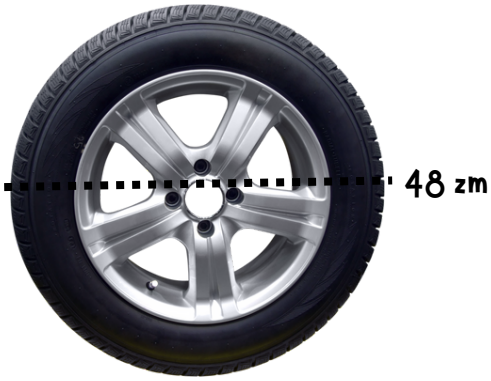

FORMA:

FORMULAK:

- **P=**
- **A=**

P= **A=**

SORTUZZ

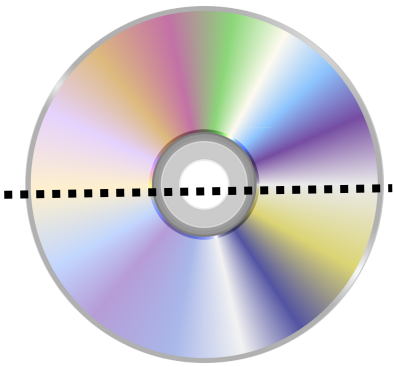

Kalkulatu irudi bakoitzaren perimetroa eta azalera:

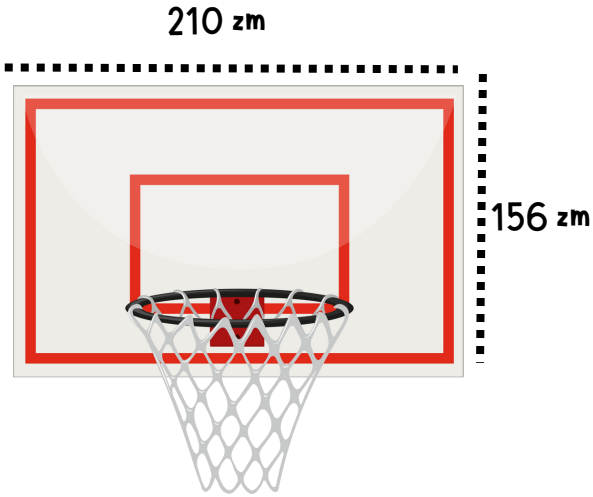

FORMA:

FORMULAK:

- **P=**
- **A=**

P= **A=**

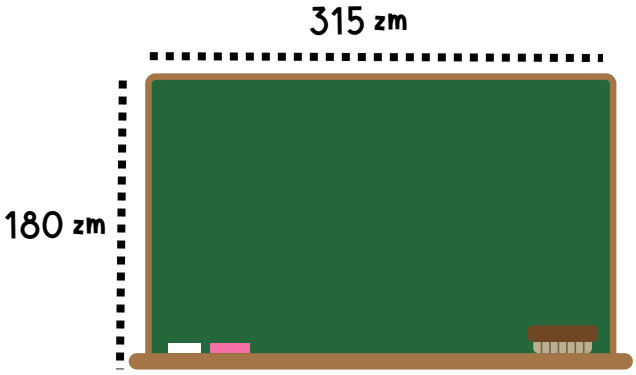

FORMA:

FORMULAK:

- **P=**
- **A=**

P= **A=**

FORMA:

FORMULAK:

- **P=**
- **A=**

P= **A=**

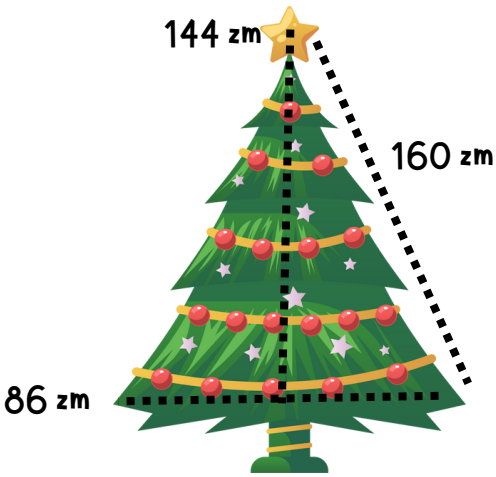

FORMA:

FORMULAK:

- **P=**
- **A=**

P= **A=**

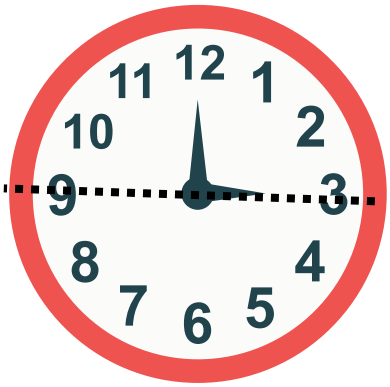

Kalkulatu irudi bakoitzaren perimetroa eta azalera:

16 zm

FORMA:

FORMULAK:

- **P=**
- **A=**

P= **A=**

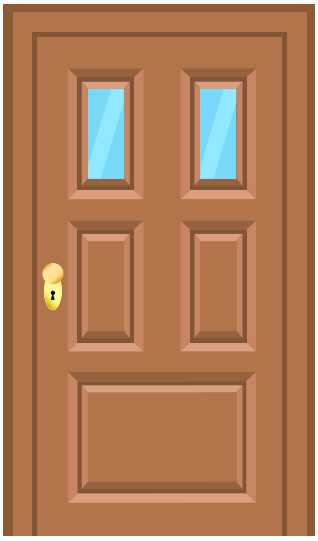

117 zm

273 zm

FORMA:

FORMULAK:

- **P=**
- **A=**

P= **A=**

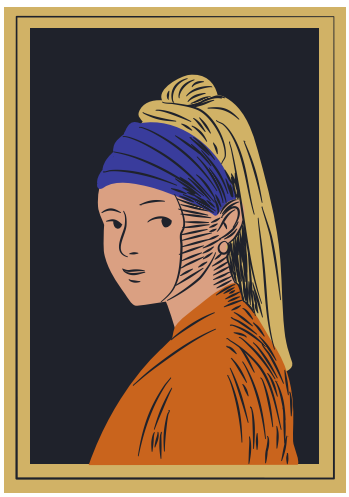

87 zm

126 zm

FORMA:

FORMULAK:

- **P=**
- **A=**

P= **A=**

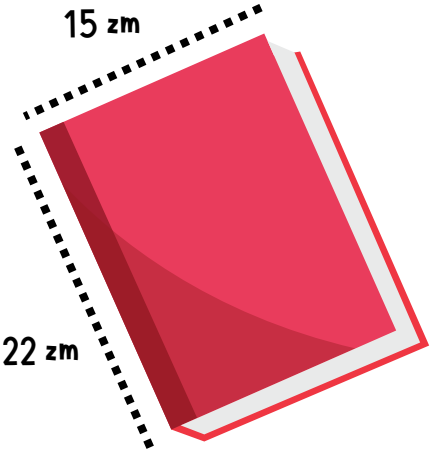

15 zm

22 zm

FORMA:

FORMULAK:

- **P=**
- **A=**

P= **A=**

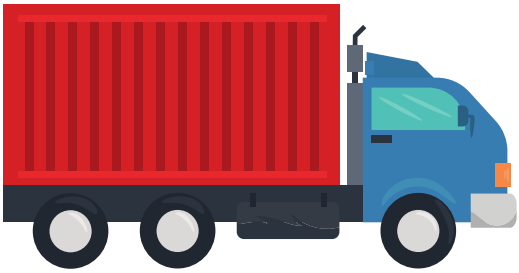

Kalkulatu irudi bakoitzaren perimetroa eta azalera:

8 m

3 m

FORMA:

FORMULAK:

- **P=**
- **A=**

P= **A=**

FORMA:

FORMULAK:

- **P=**
- **A=**

P= **A=**

180 zm

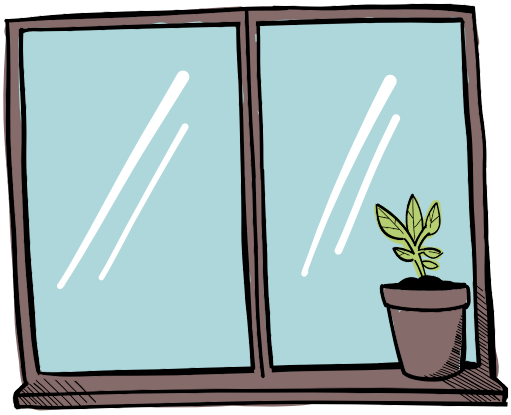

10 zm

FORMA:

FORMULAK:

- **P=**
- **A=**

P= **A=**

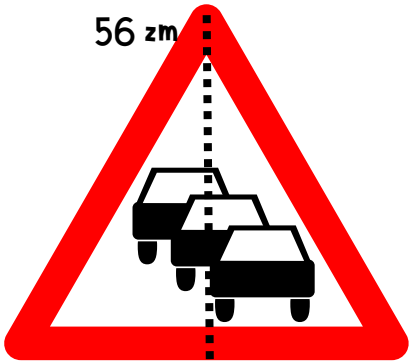

FORMA:

FORMULAK:

- **P=**
- **A=**

P= **A=**

56 zm

35 zm

Kalkulatu irudi bakoitzaren perimetroa eta azalera:

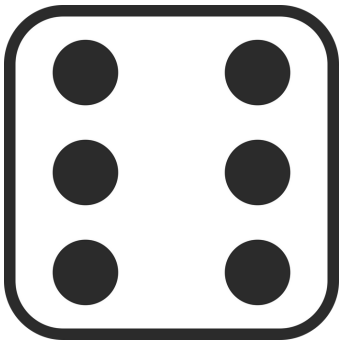

2 zm

FORMA:

FORMULAK:

- **P=**
- **A=**

P= **A=**

156 zm

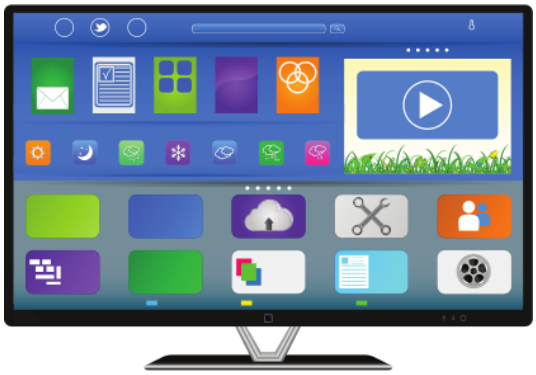

54 zm

FORMA:

FORMULAK:

- **P=**
- **A=**

P= **A=**

48 zm

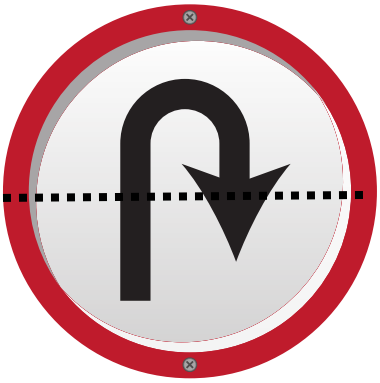

FORMA:

FORMULAK:

- **P=**
- **A=**

P= **A=**

18 zm

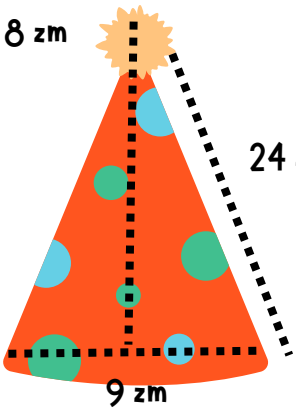

24 zm

9 zm

FORMA:

FORMULAK:

- **P=**
- **A=**

P= **A=**