ORDUAK

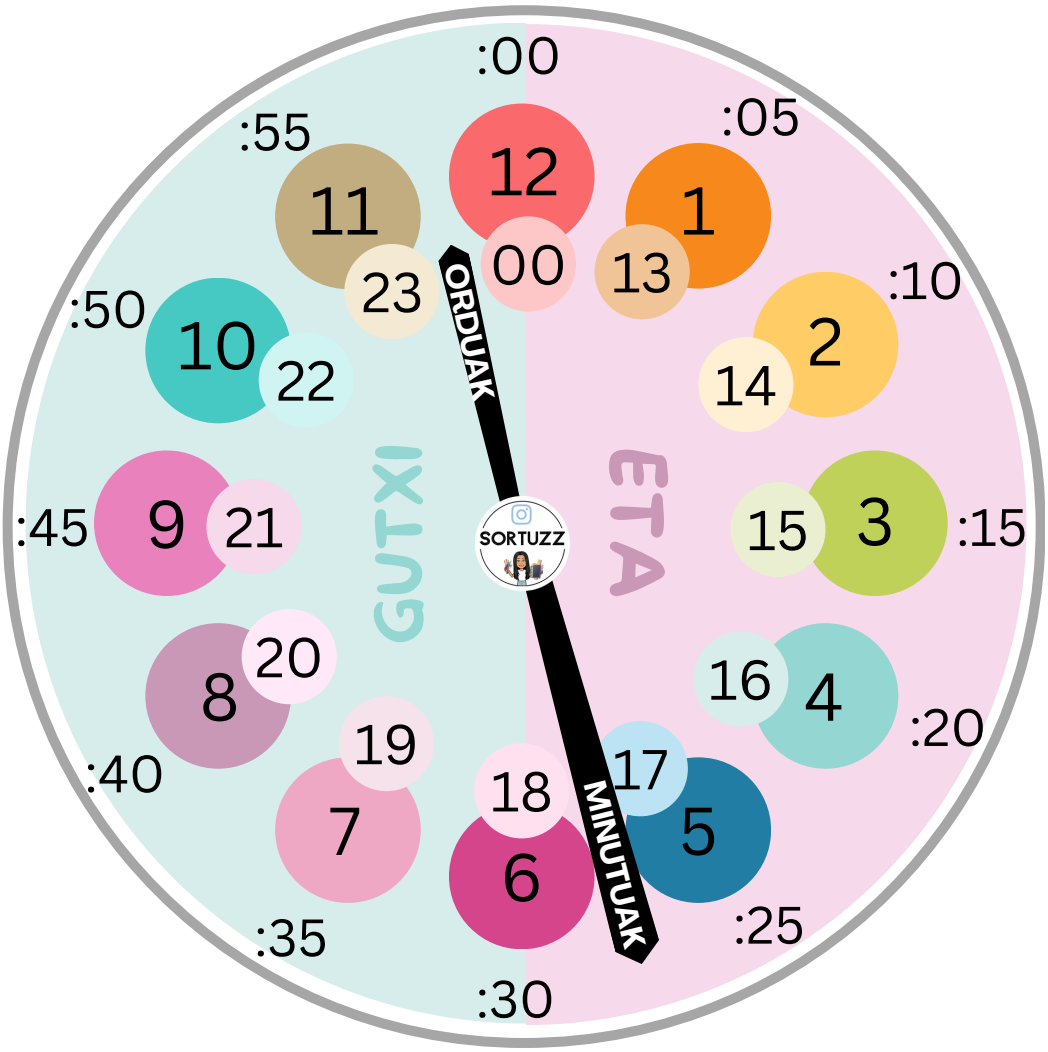

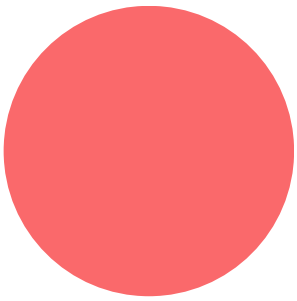

PUNTUAN

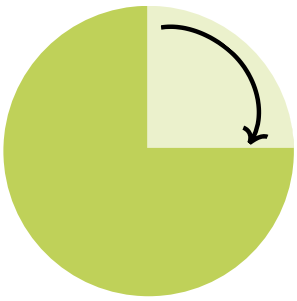

ETA LAURDEN

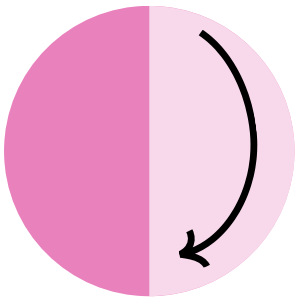

ETA ERDIAK

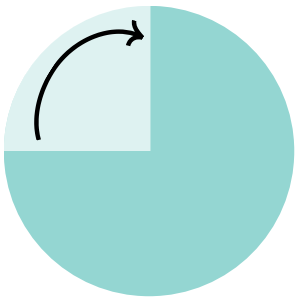

LAURDEN GUTXIAGO

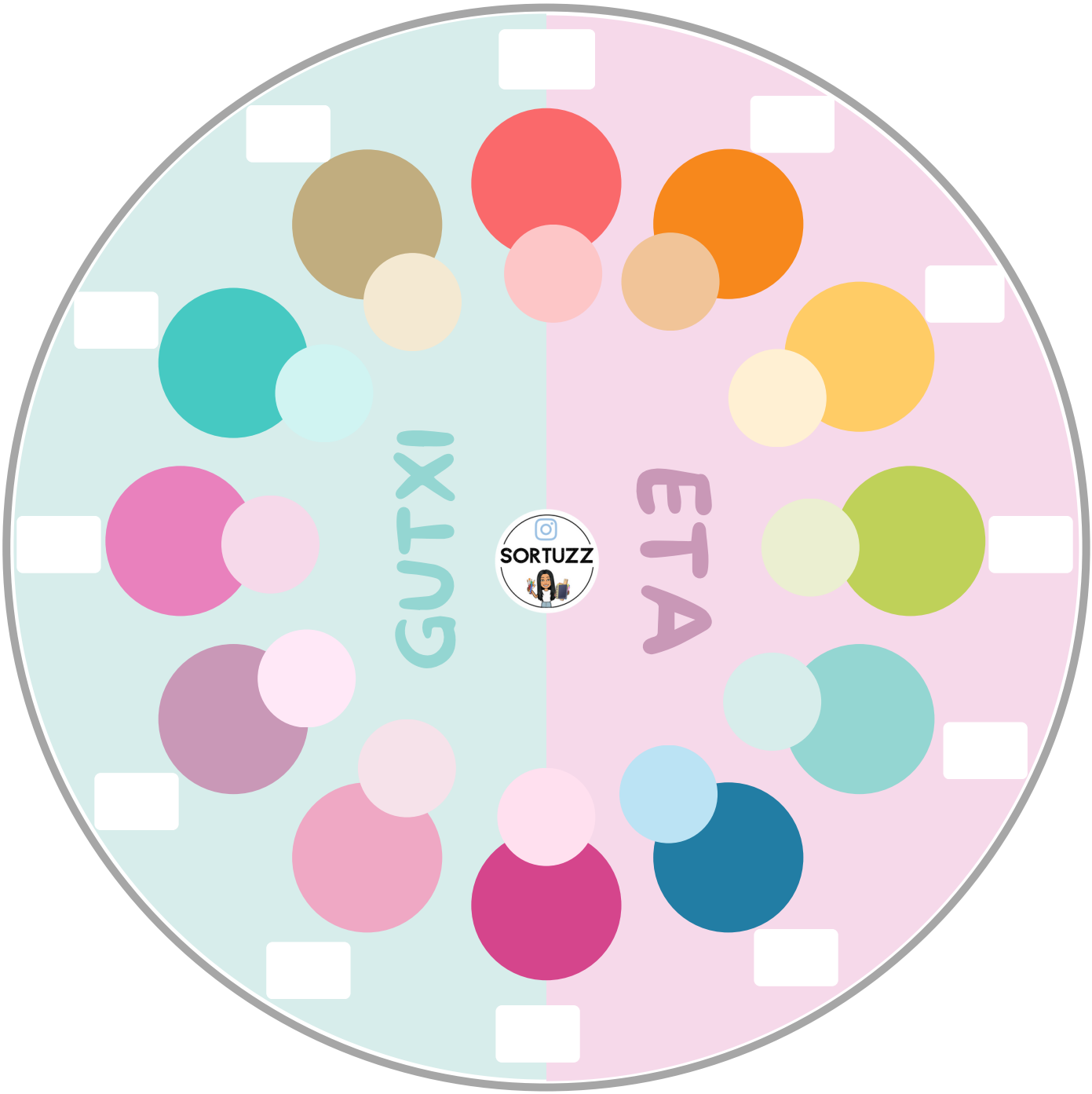

Sortu zure erlojua: moztu, plastifikatu eta manipulatu errazago ikasteko.

MINUTUAK

ORDUAK

Erlazionatu erloju bakoitzak daukan zenbakia idatzitako ordu zuzenarekin (ikusi adibidea).

1 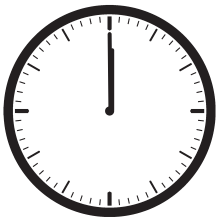

2 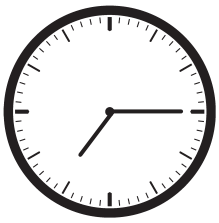

3 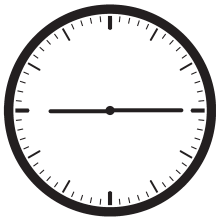

4 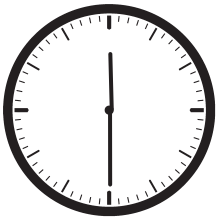

5 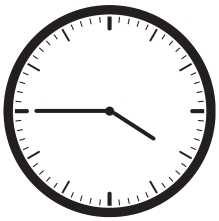

Bederatziak eta laurden dira.

Hamabi eta erdiak dira.

Hamar eta erdiak dira.

Zazpiak eta laurden dira.

1 Hamabiak dira.

Laurak eta laurdenak dira.

Hiruak eta laurden dira.

Bederatziak dira.

Hamaikak eta laurden dira.

Zortziak dira.

6 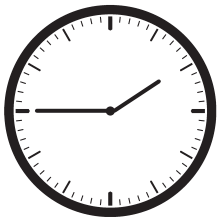

7 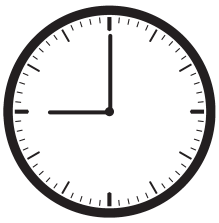

8 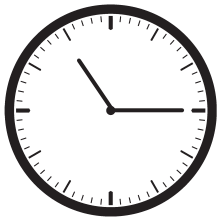

9 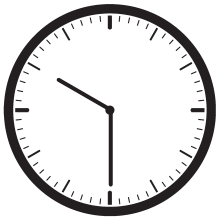

10 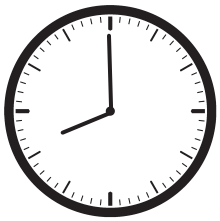

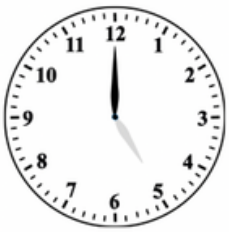

Begiratu erlojuari, zer ordu da? Aukeratu kasu bakoitzean hiru aukeren artean zuzena dena.

BOSTAK

ZAZPIAK

HAMAIKAK

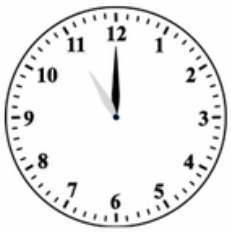

HAMAIKAK

BEDERATZIAK

ORDU BATA

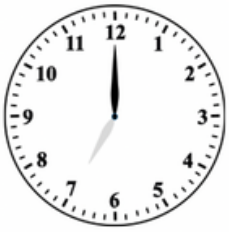

HAMARRAK

LAURAK

ZAZPIAK

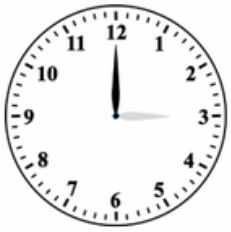

SEIAK

HIRURAK

ZORTZIAK

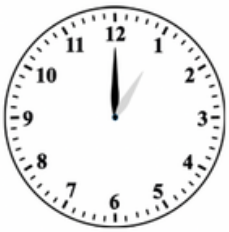

ORDU BATA

HAMARRAK

BOSTAK

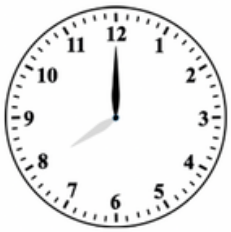

BOSTAK

HAMAIKAK

ZORTZIAK

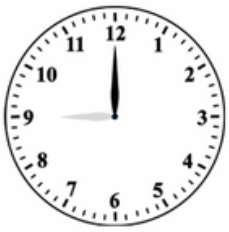

BEDERATZIAK

ORDU BATA

LAURAK

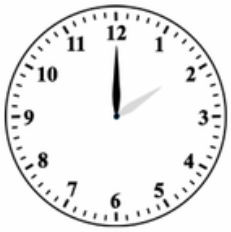

ORDU BIAK

ZAZPIAK

BOSTAK

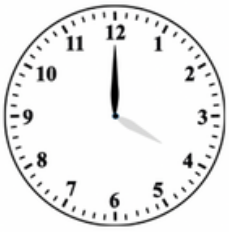

HAMAIKAK

LAURAK

HIRURAK

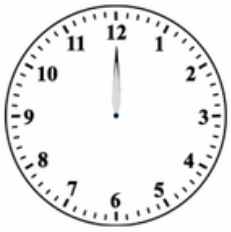

ORDU BATA

HAMABIAK

BEDERATZIAK

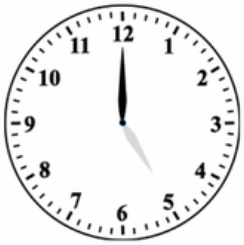

Begiratu erlojuari, zer ordu da? Aukeratu kasu bakoitzean hiru aukeren artean zuzena dena.

BOSTAK

SEIRAK

HAMAIKAK

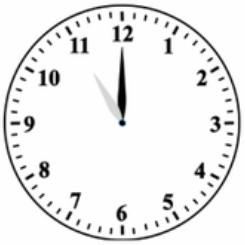

ORDU BIAK

HAMABIAK

HAMAIKAK

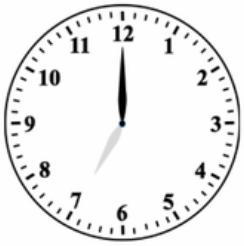

HAMARRAK

HIRURAK

ZAZPIAK

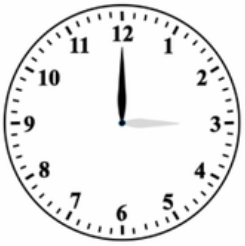

HAMARRAK

HIRURAK

ZORTZIAK

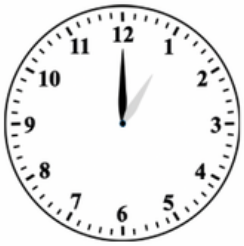

ORDU BATA

HAMABIAK

SEIRAK

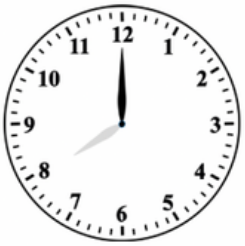

ORDU BATA

ZORTZIAK

BEDERATZIAK

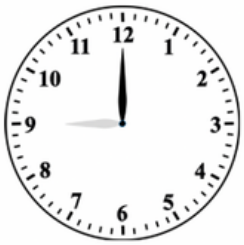

ORDU BATA

BEREDATZIAK

BOSTAK

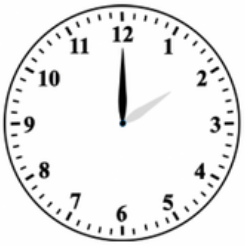

ORDU BIAK

BOSTAK

ORDU BATA

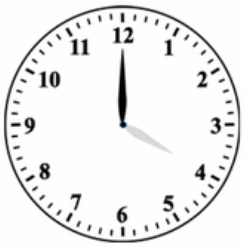

ORDU BIAK

LAURAK

ZAZPIAK

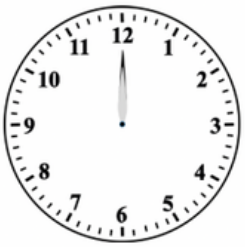

SEIAK

HAMAIKAK

HAMABIAK

Idatzi letraz erloju bakoitzak markatzen duen ordua.

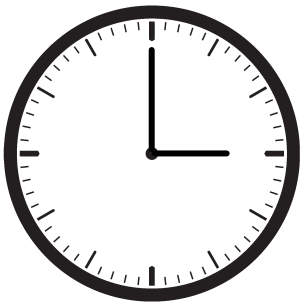

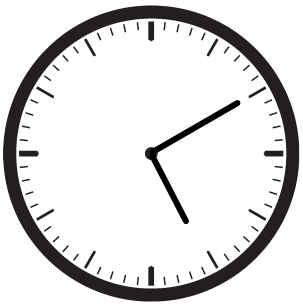

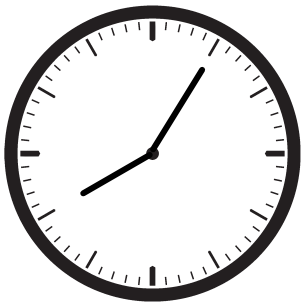

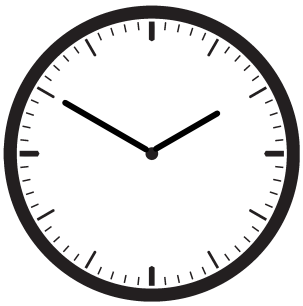

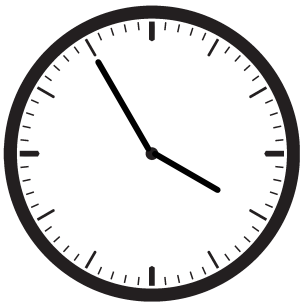

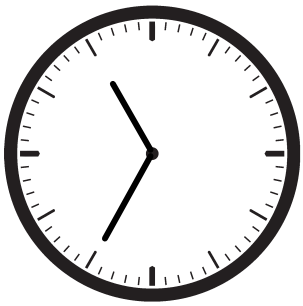

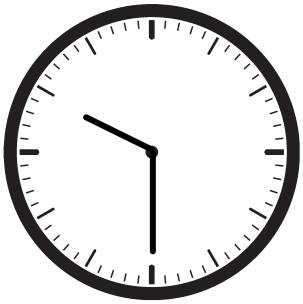

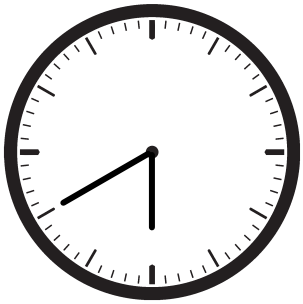

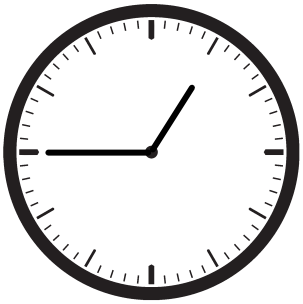

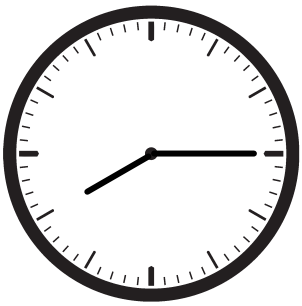

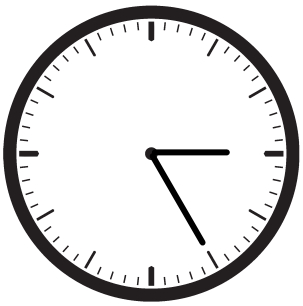

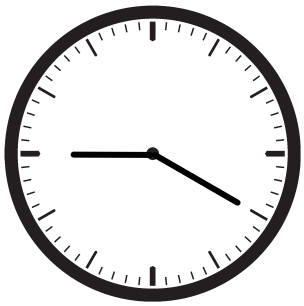

Irakurri errutina bakoitza zein ordutan egiten den eta islatu ordua erloju bakoitzean.

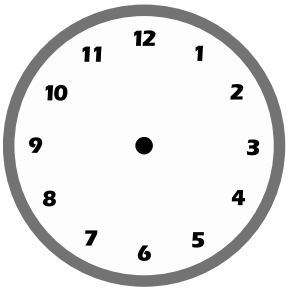

Mario 06:00etan jaikitzen da

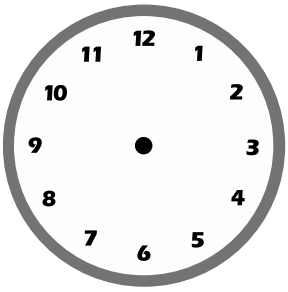

Rociok hortzak garbitzen ditu 06:15etan

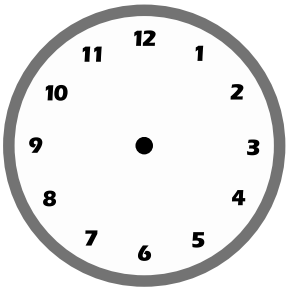

Lisak dutxa bat hartzen du 06:45etan

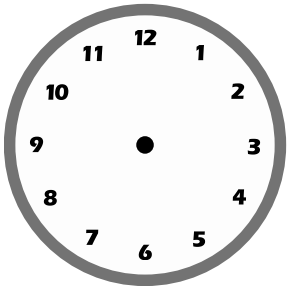

Juan 7:00etan janzten da

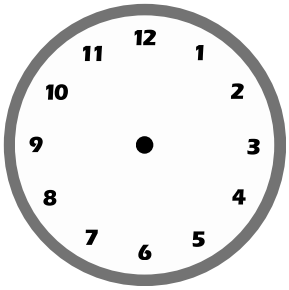

Carlak oinetakoak janzten ditu 7:15etan

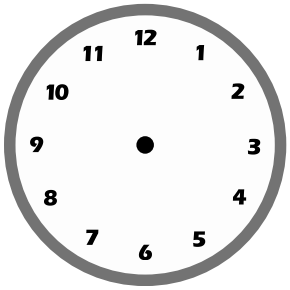

Aitana 7:30etan ateratzen da etxetik

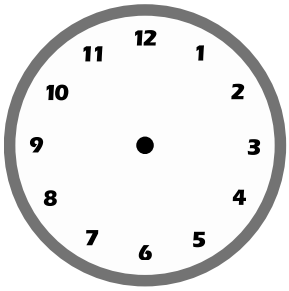

Haurrak 11:30etan joaten dira atsedenaldira

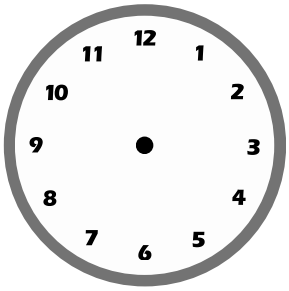

Ikasleek 14:15etan jaten dute.

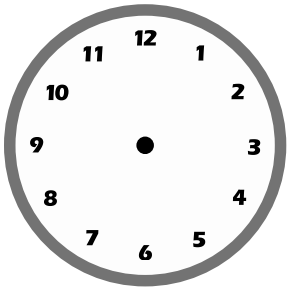

Klaseak 16:45etan amaitzen dira.

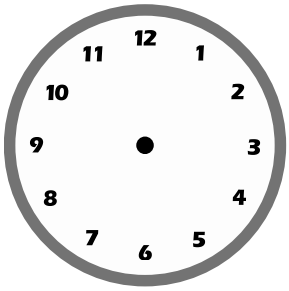

Enekok 18:10etan egiten ditu etxeko lanak.

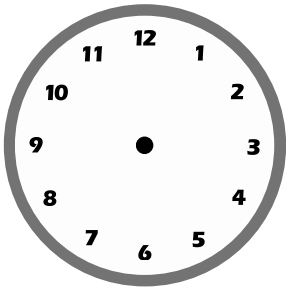

Mariak 21:20etan afaldu du.

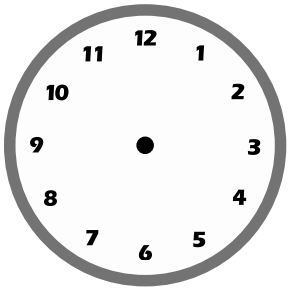

Karlos 11:00etan ohera doa

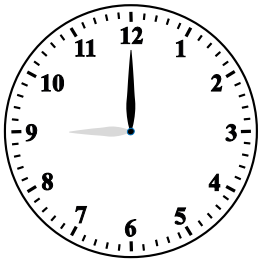

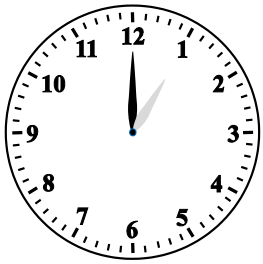

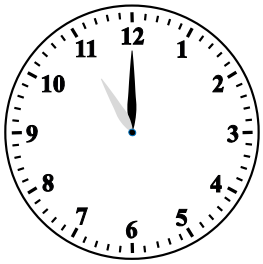

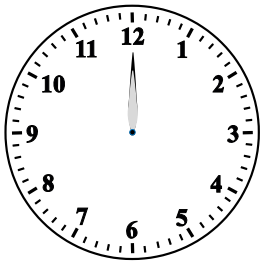

Lotu testu bakoitza dagokion erlojuarekin.

HIRURAK DIRA

ZAZPIAK DIRA

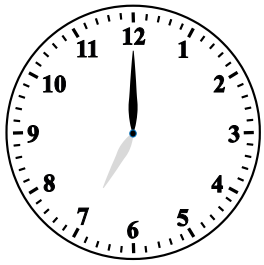

ZORTZIAK DIRA

ORDU BATA DA

HAMAIKAK DIRA

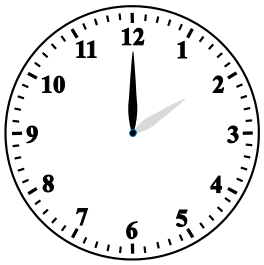

LAURAK DIRA

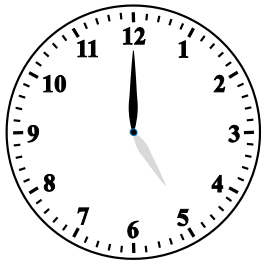

ORDU BIAK DIRA

BEDERATZIAK DIRA

HAMABIAK DIRA

BOSTAK DIRA

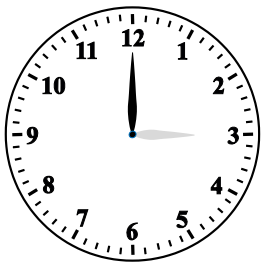

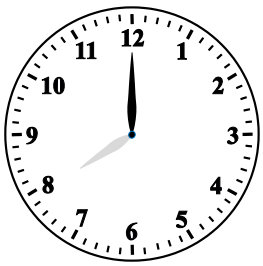

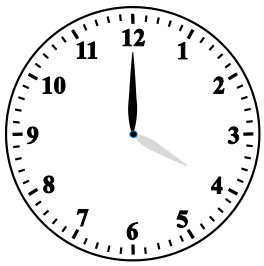

Begiratu erloju digitalari eta transferitu erloju analogikora.

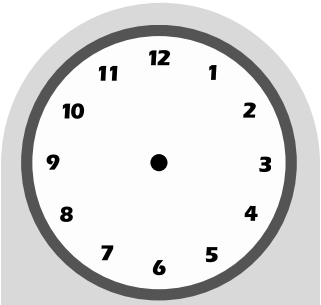
6:15

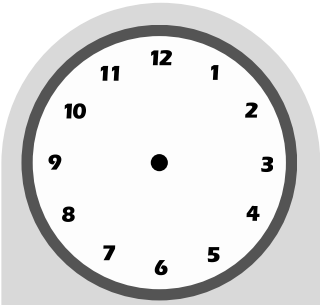
16:35

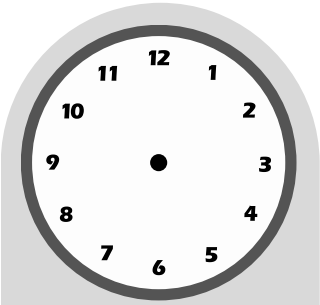
00:50

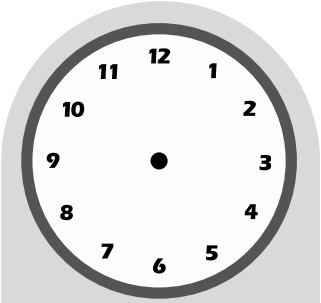
7:35

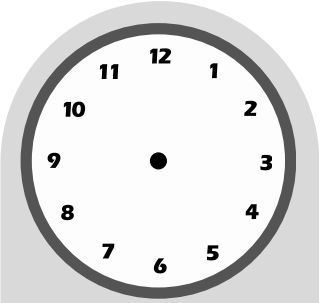
8:00

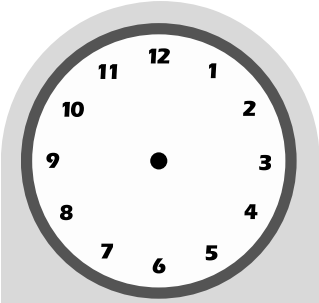
8:15

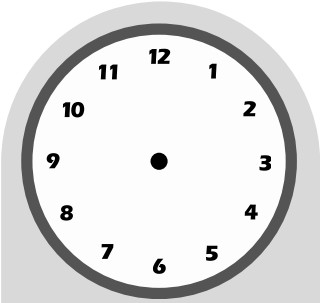
9:45

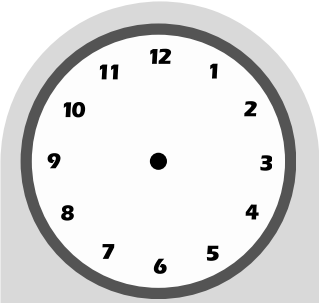
10:00

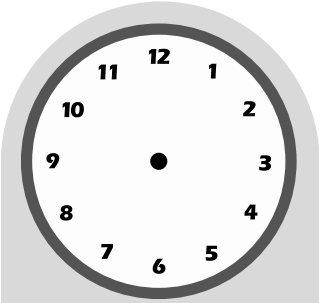
11:25

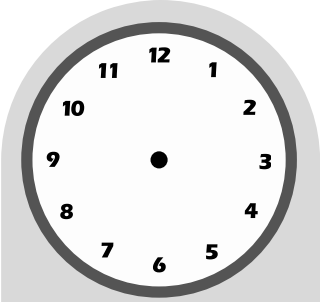
12:05

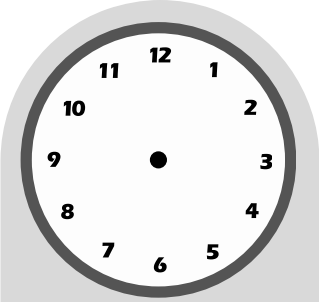
13:35

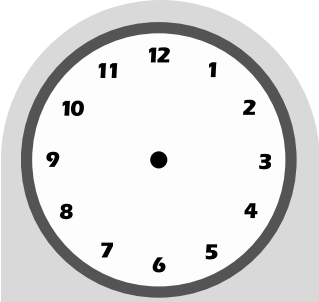
15:50

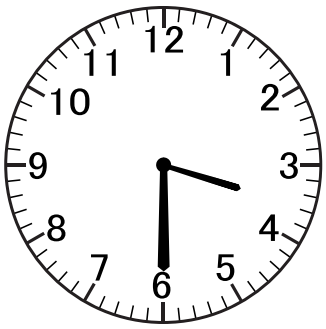

Begiratu erloju analogikoari eta idatzi ordua modu digitalean.

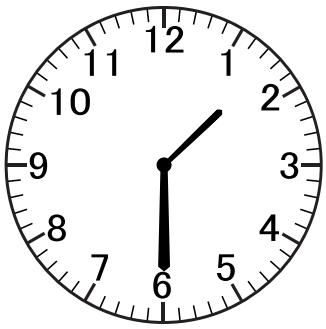

:

:

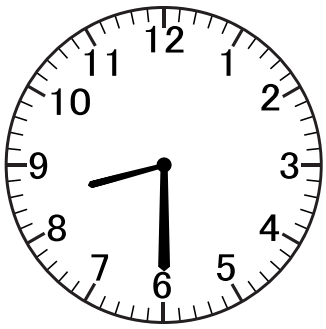

:

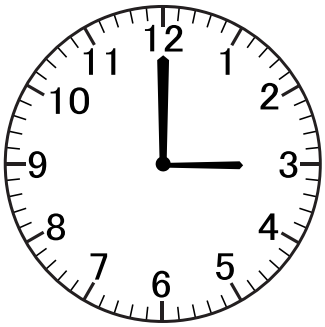

:

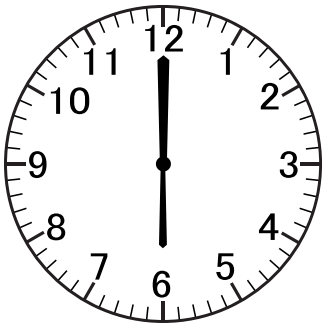

:

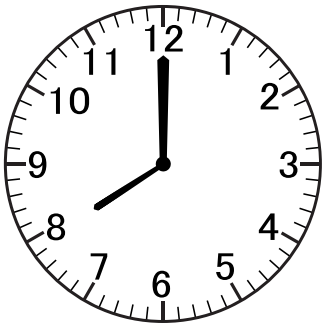

:

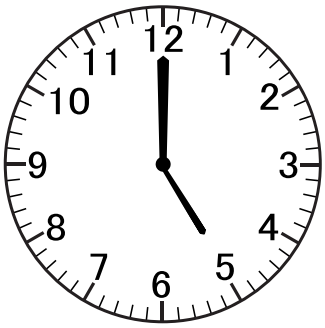

:

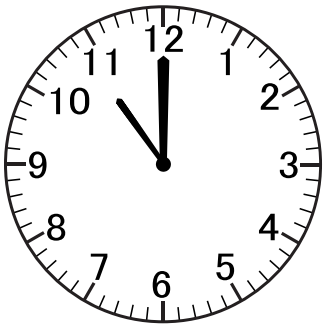

:

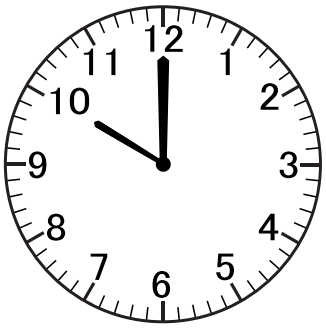

:

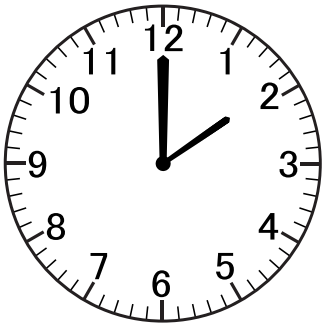

:

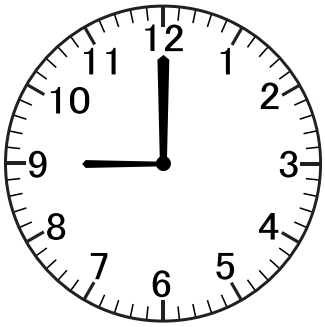

:

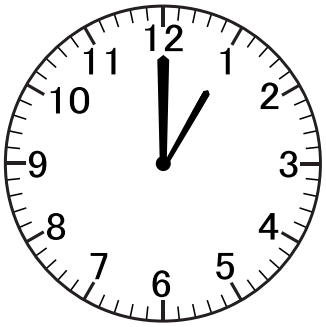

:

Begiratu erloju digitalei eta idatzi letras ze ordu den.

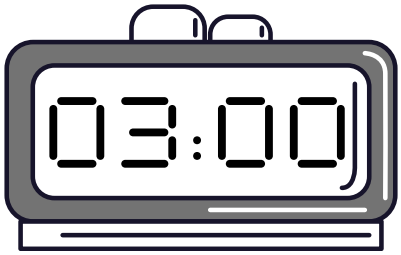

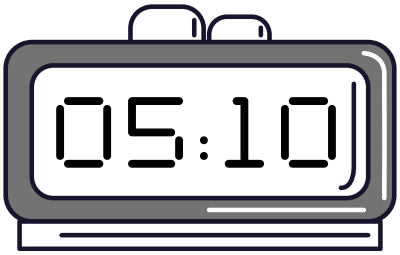

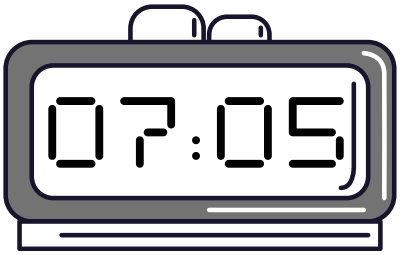

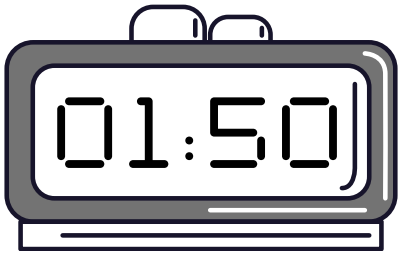

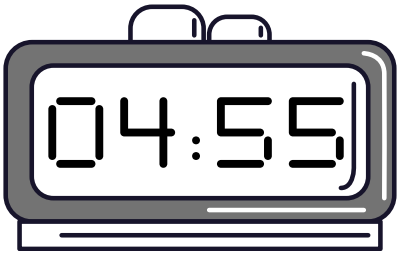

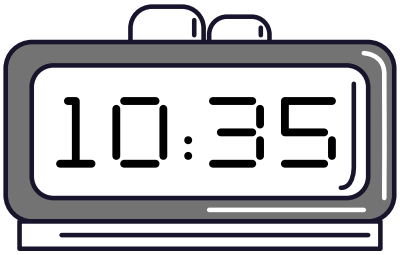

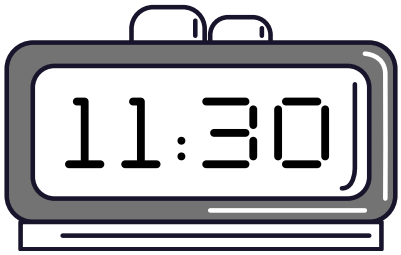

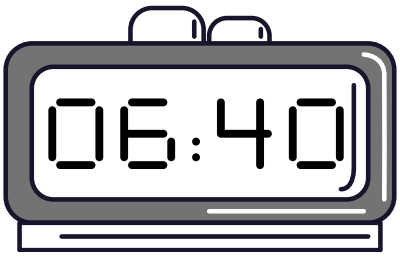

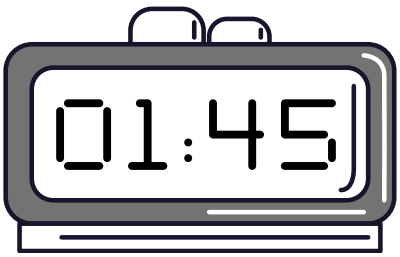

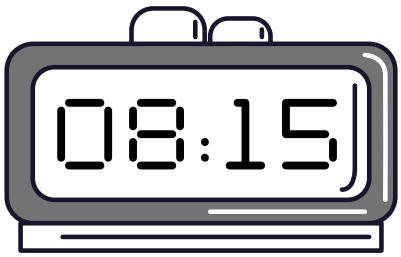

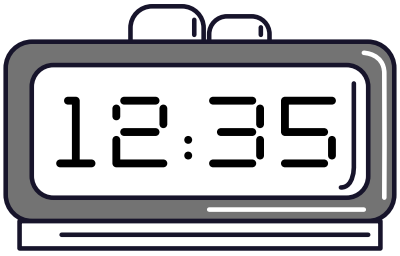

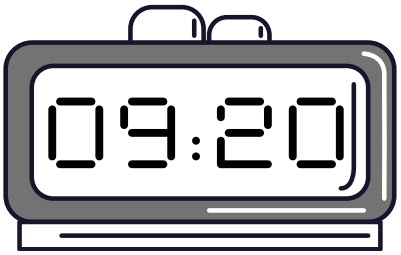

Idatzi erloju digital bakoitzean kasu bakoitzean dagokion ordua.

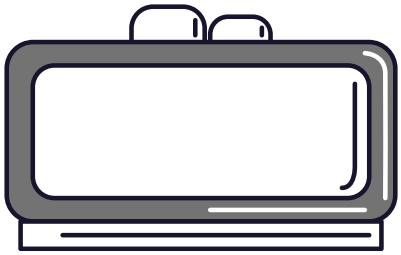

Arratsaldeko bostak eta laurden dira

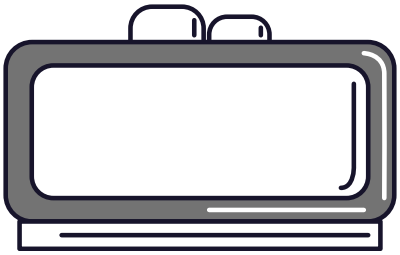

Goizeko zazpiak eta erdiak dira

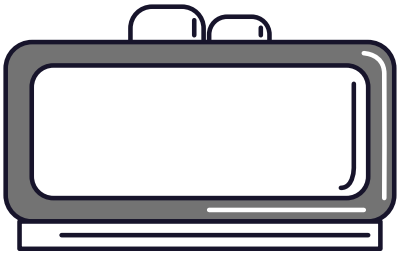

Eguerdiko hamabiak eta laurden dira

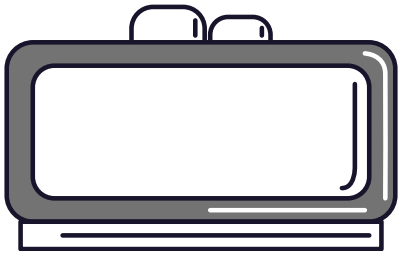

Arratsaldeko hirurak eta hogei dira

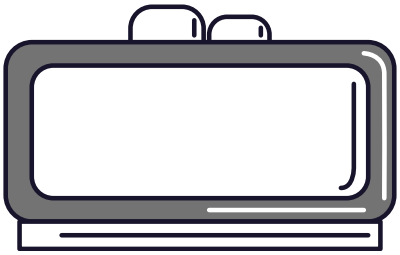

Goizeko zortziak eta bost dira

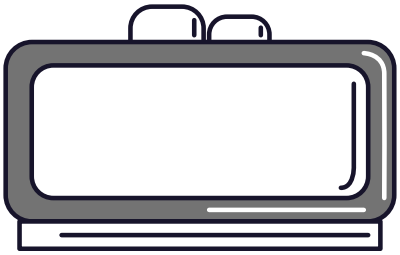

Goizeko ordu batak eta erdiak dira

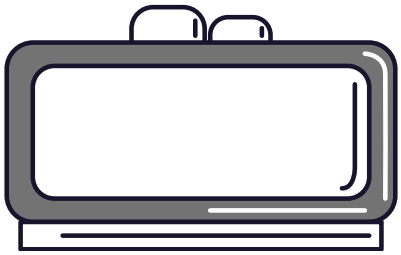

Arratsaldeko seiak eta laurden dira

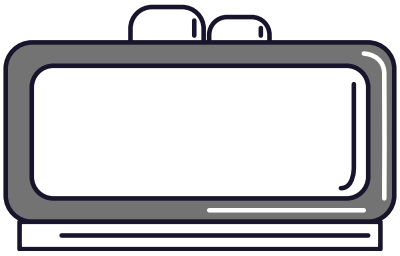

Goizeko bostak laurden gutxi dira

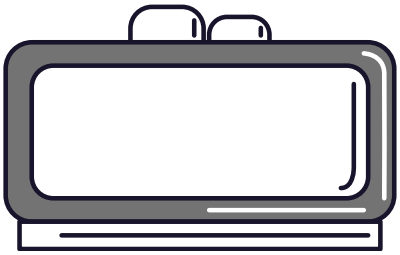

Gaueko hamabi eta erdiak dira

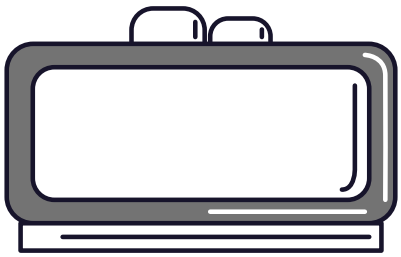

Arratsaldeko hamarrak hamar gutxi dira

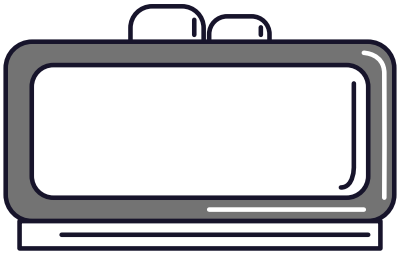

Goizeko sei eta erdiak dira

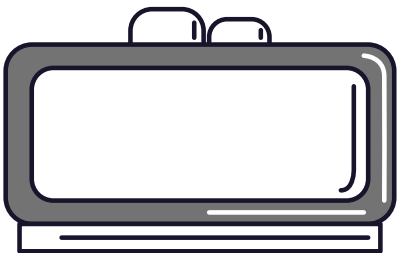

Eguerdiko ordu biak eta hogei dira